GCE AS/A level

1202/01

S15-1202-01

GEOGRAPHY – G2

Changing Human Environments

P.M. FRIDAY, 15 May 2015

1 hour 30 minutes

1202
010001

ADDITIONAL MATERIALS

In addition to this examination paper, you will need **one** 12 page answer book.

INSTRUCTIONS TO CANDIDATES

Use black ink or black ball-point pen.

Answer **all** questions.

Write your answers in the separate answer book provided.

Write your name, centre number and candidate number in the spaces at the top of the answer book.

INFORMATION FOR CANDIDATES

Each question carries **25** marks.

The number of marks is given in brackets at the end of each question or part-question.

You are reminded that assessment will take into account the quality of written communication used in your answers.

THIS PAPER REQUIRES THAT YOU MAKE THE FULLEST POSSIBLE USE OF APPROPRIATE EXAMPLES IN SUPPORT OF YOUR ANSWERS. SKETCH-MAPS AND DIAGRAMS SHOULD BE INCLUDED WHERE RELEVANT.

© WJEC CBAC Ltd.

G2 – CHANGING HUMAN ENVIRONMENTS

Answer **all** *questions.*

Make the fullest possible use of examples in support of your answers.

Figure 1: Population structure of China in 2012

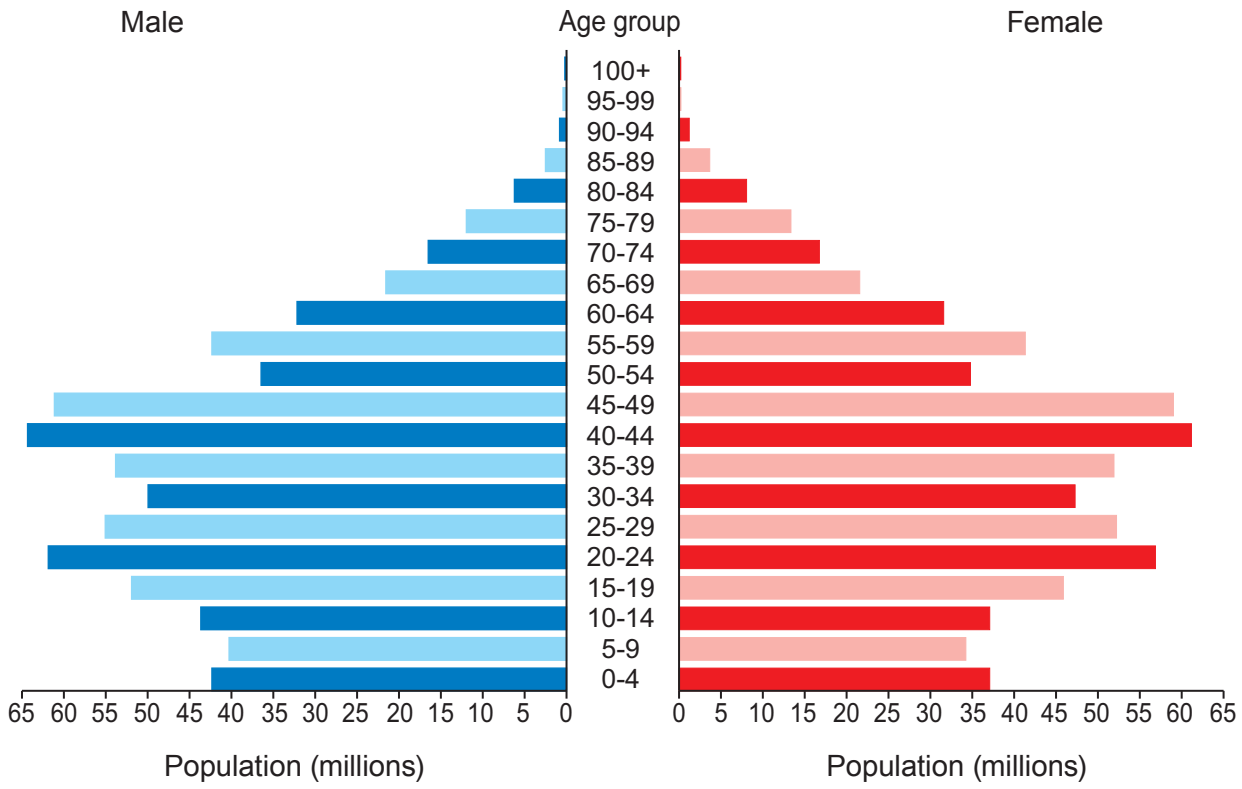

Source: adapted from CIA World Factbook 2013

1. *(a)* Use **Figure 1** to describe the population structure of China in 2012. [5]

(b) Explain differences in fertility between countries or regions. [10]

(c) Outline some of the impacts of migration on a country or region. [10]

1202
010003

Figure 2

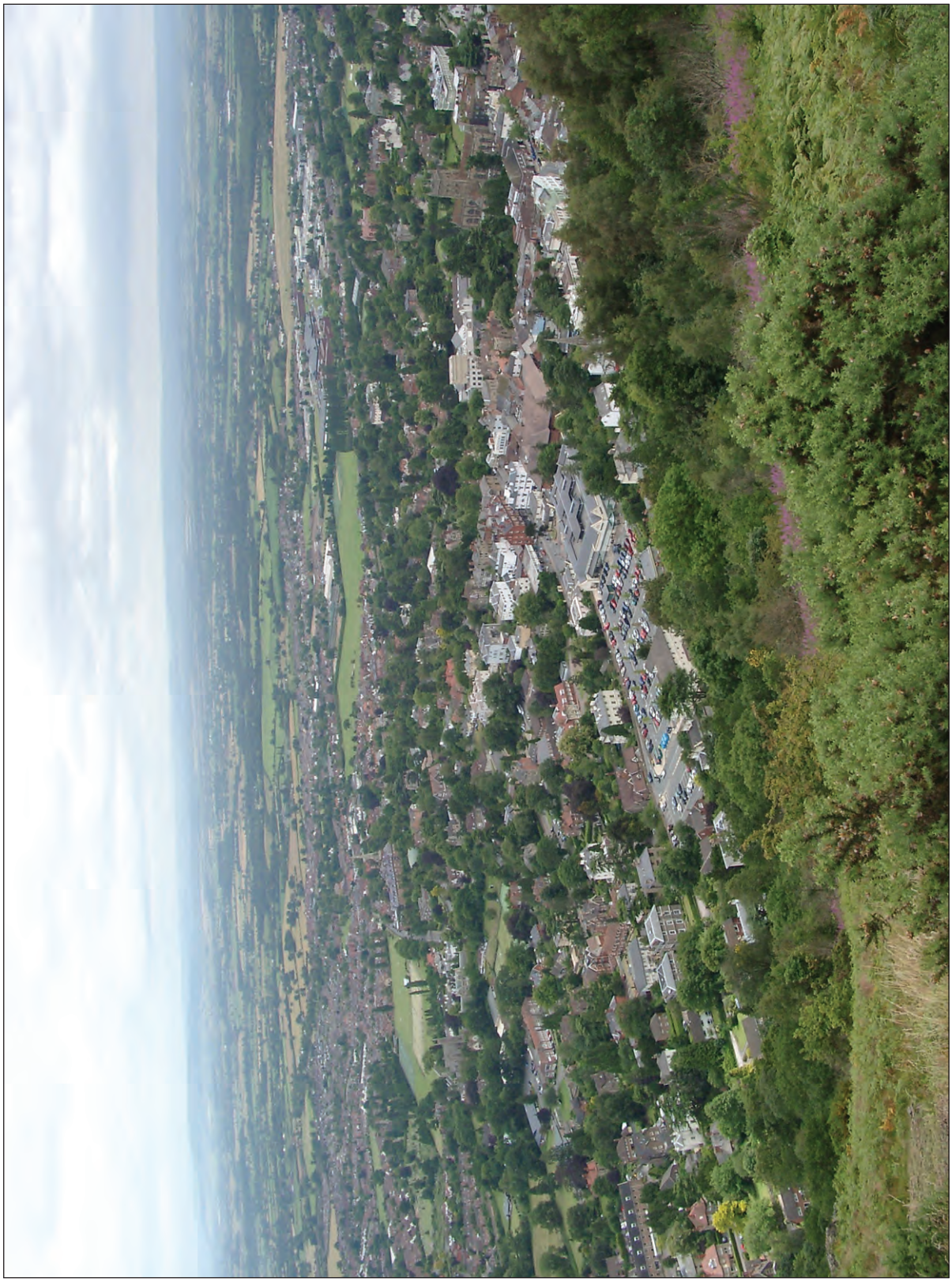

Source: R. Rowbottom

2. *(a)* Use **Figure 2** to describe the variety of land uses and their locations. [5]

(b) Explain why people move away from large urban areas to live in more rural areas. [10]

(c) Describe attempts to maintain a vibrant CBD. [10]

Figure 3: Brandon Shopping Centre, Motherwell, Scotland, 2010

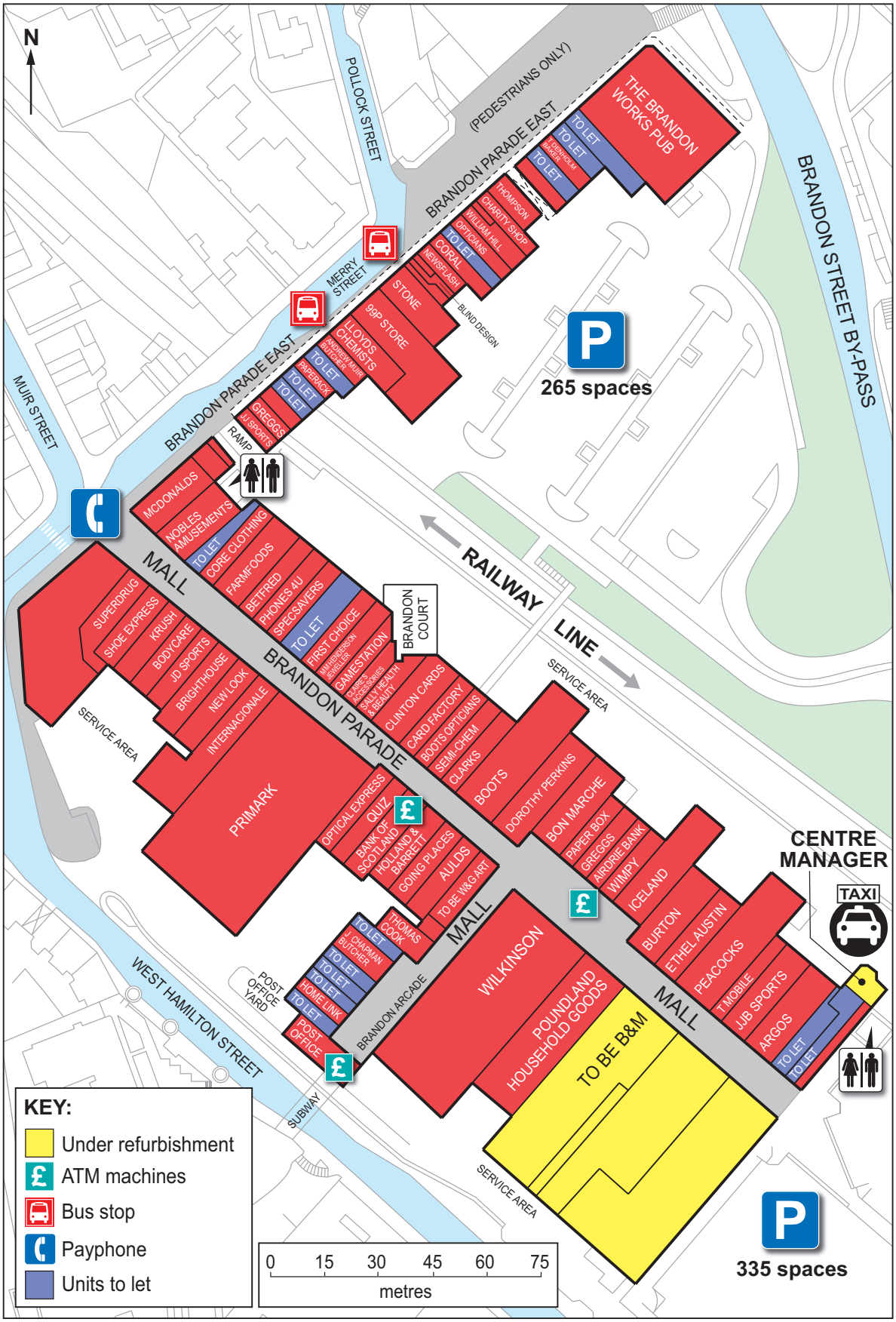

Source: adapted from http://www.brandonshoppingcentre

3. *(a)* Use **Figure 3** to describe the distribution of vacant shop units labelled TO LET. [7]

(b) Describe and justify other information that may be obtained to investigate vacant shop units in the area shown in **Figure 3**. [8]

(c) Describe how you collected information for your investigation into a changing human environment.

You should state clearly the question that you have investigated. [10]

END OF PAPER